Algebra 2

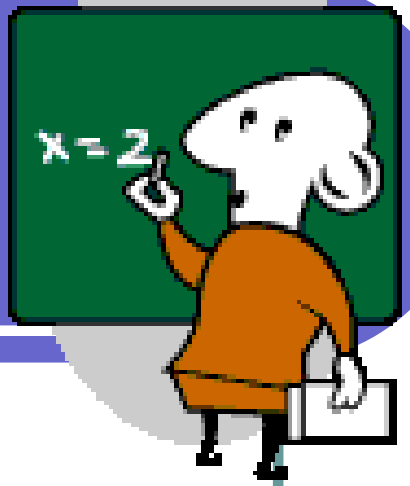

Inputs and outputs

Exercises 5

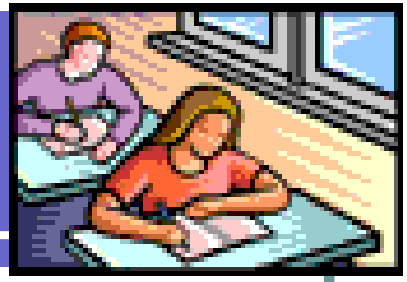

- Here are single number machines
- What is the action since we know what the input and output are?

a

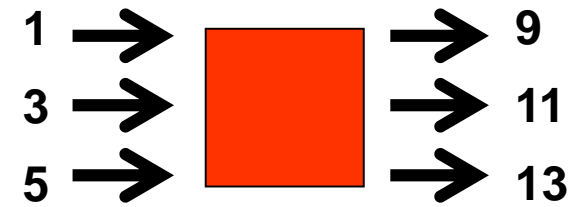

b

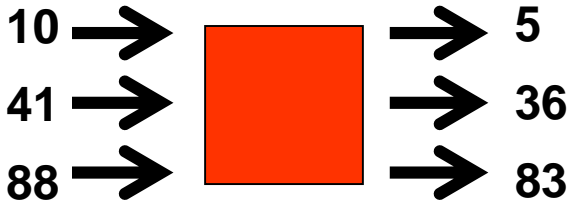

c

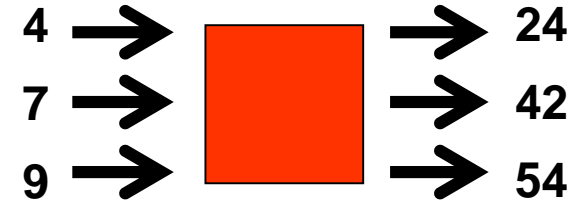

d

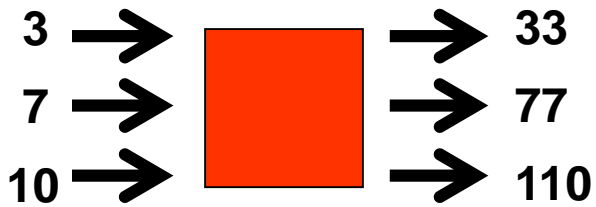

e

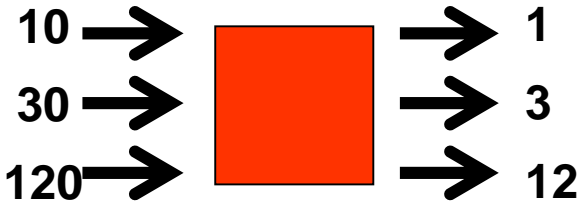

f

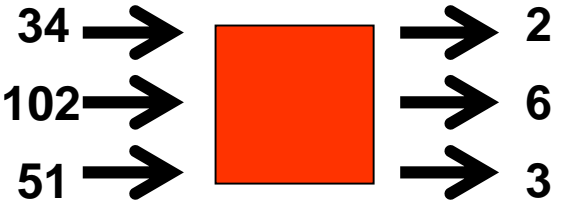

Exercises 6

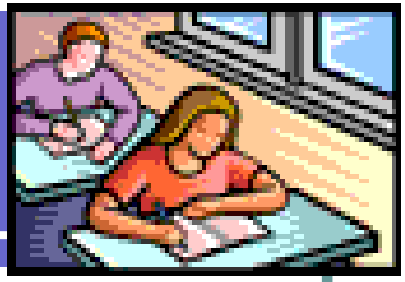

- Here are single number machines
- What is the action since we know what the input and output are?

a

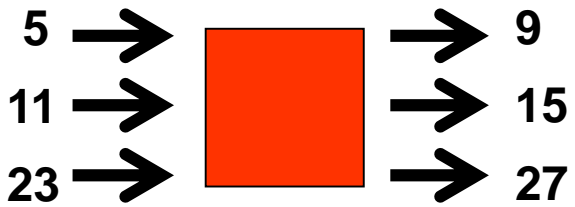

b

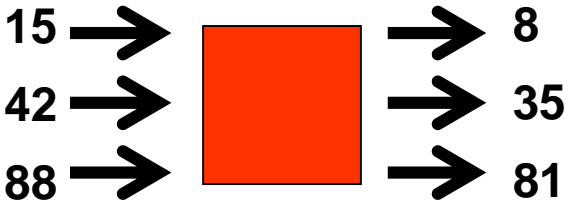

c

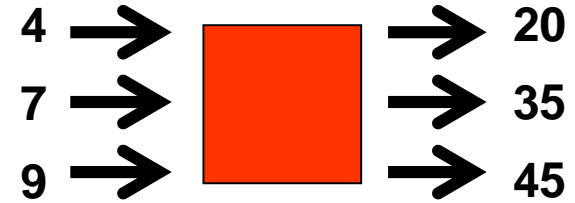

d

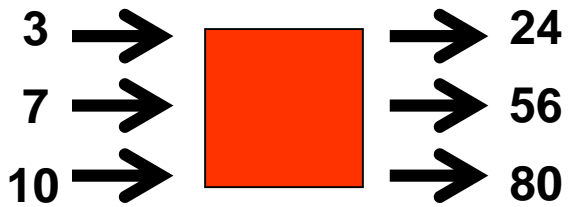

e

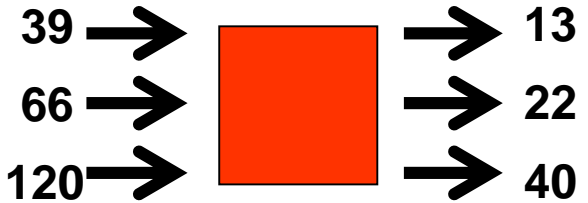

f

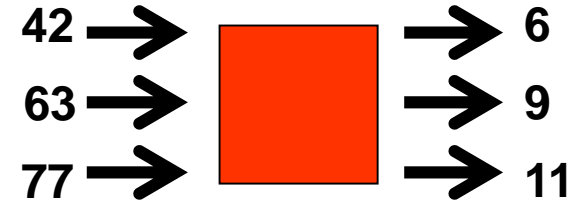