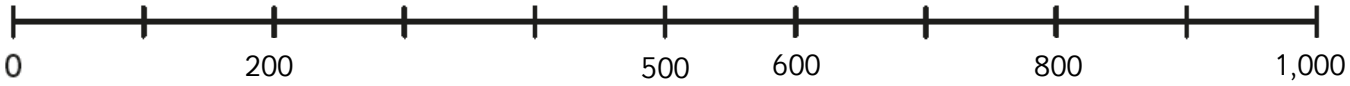

Position any missing numbers on the number line.

The missing numbers are: _____

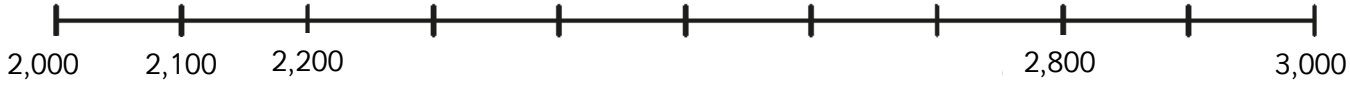

Position any missing numbers on the number line.

The missing numbers are: _____

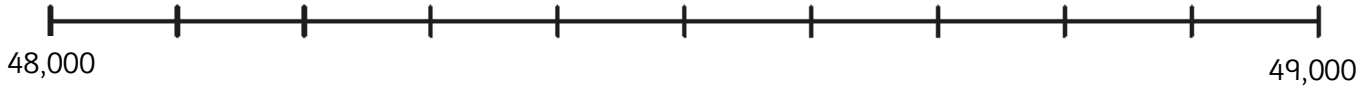

Position any missing numbers on the number line.

The missing numbers are: _____

What numbers are the arrows pointing to?

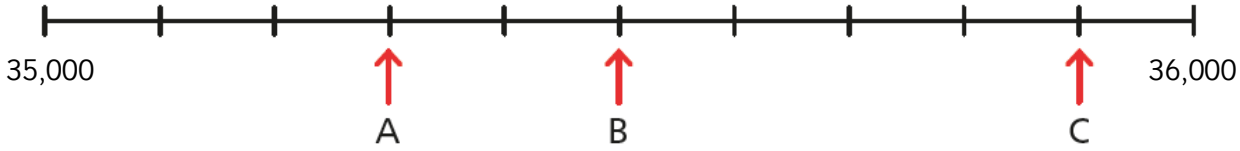


Place all of the numbers that lie between points A and B.

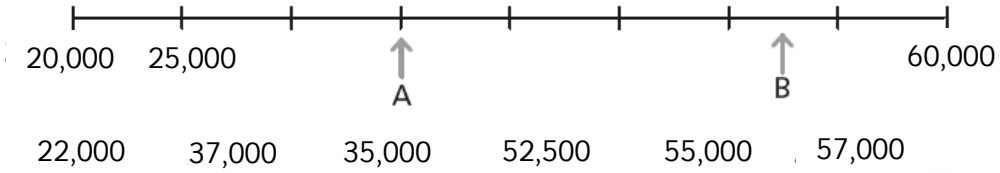


Point to where each price would appear on each of these number lines.

**a)**

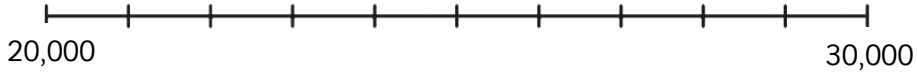


**b)**

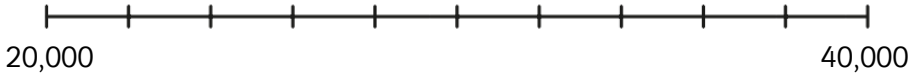


**c)**

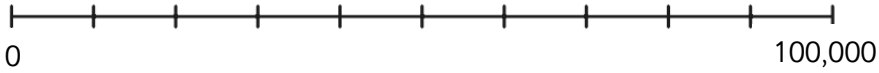


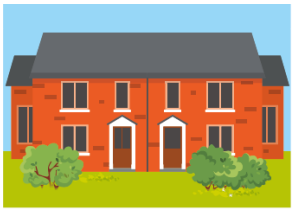

25,000

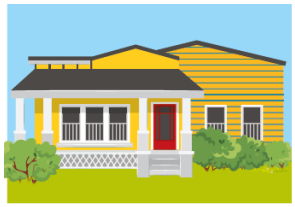

29,000